Chance Fishing

Look at the fish closely and then answer the chance questions.

1.

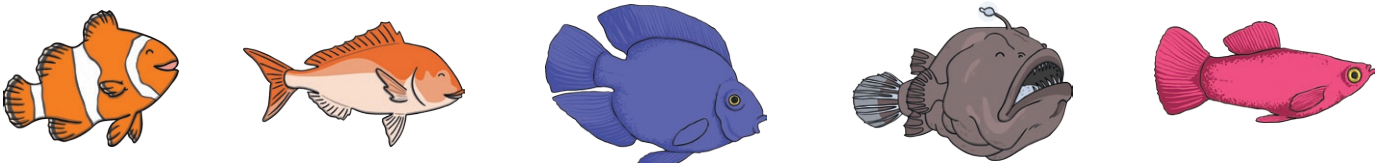

Circle the fish you might catch.

visit twinkl.com

2.

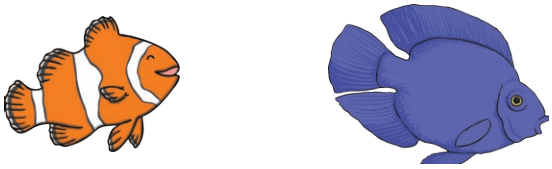

Circle the fish you have the most chance of catching and explain why?

3.

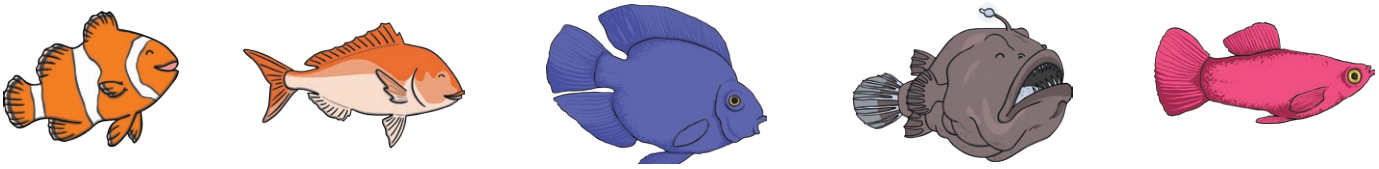

Circle the two fish you have the same chance of catching.

4.

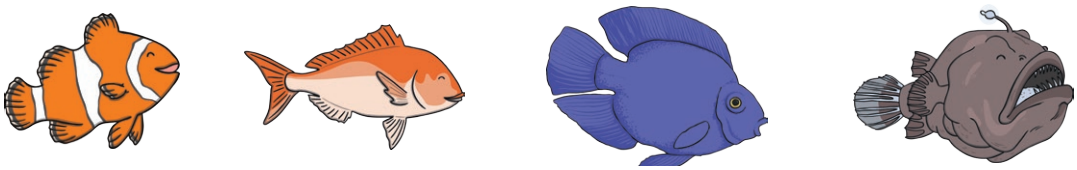

Circle the fish you have the least chance of catching and explain why?

5.

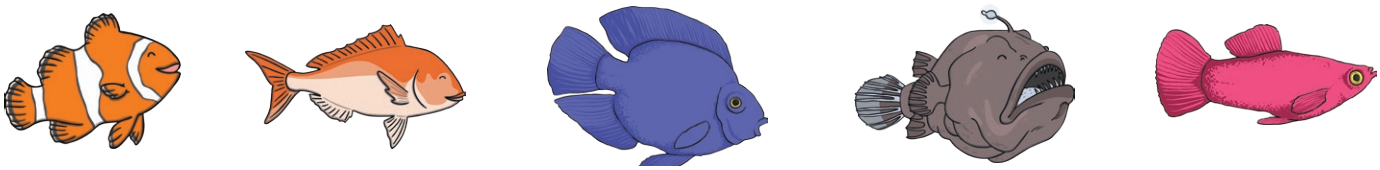

Circle the fish that you won't catch and explain why?

visit twinkl.com

6.

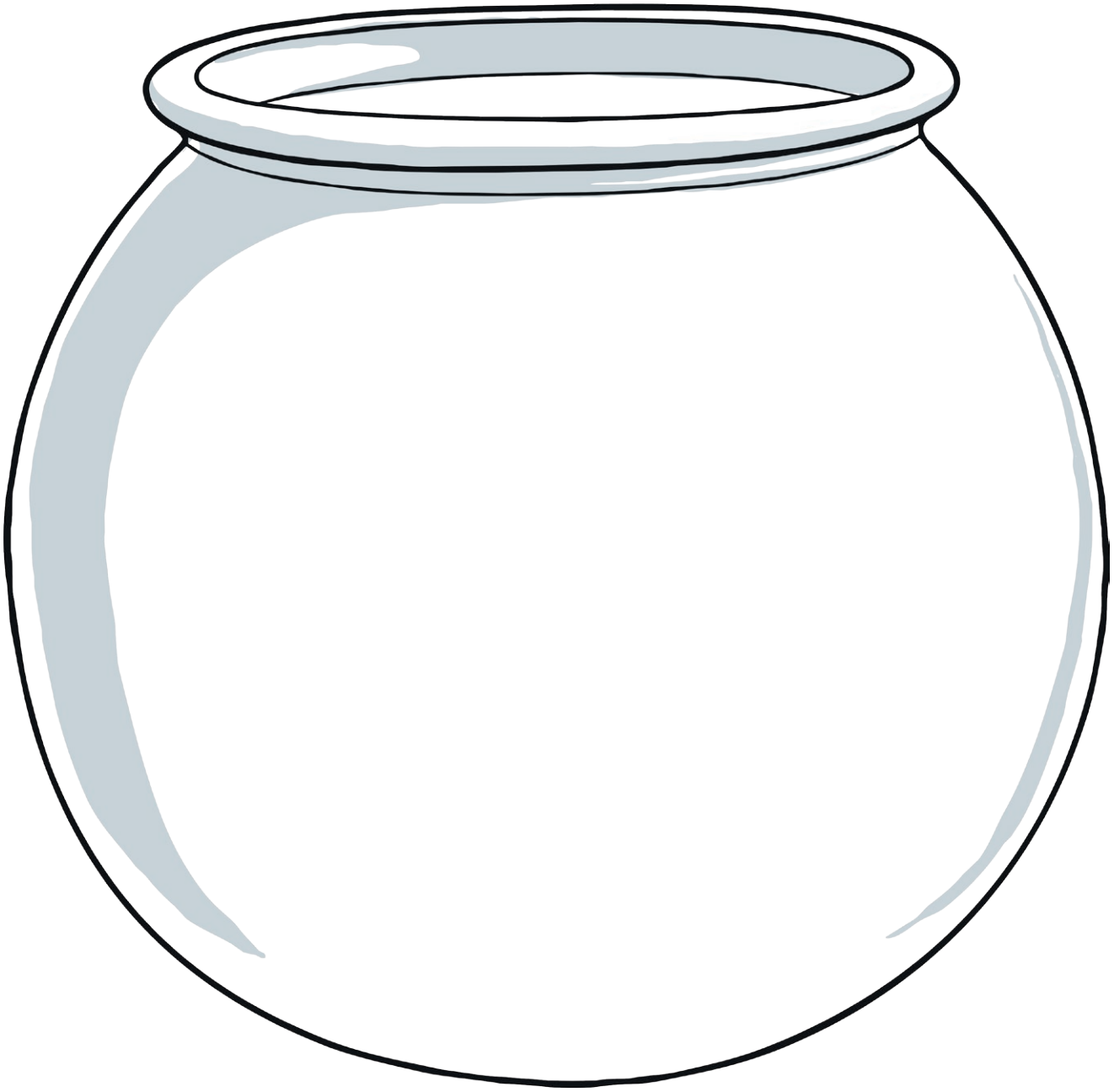

Draw fish in the bowl below to make this sentence true:
   I **will** catch a blue fish.

visit twinkl.com

Chance Fishing – Answers

1.

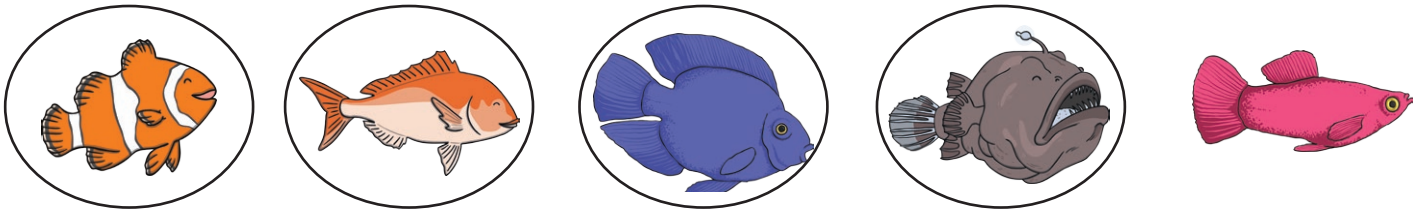

Circle the fish you might catch.

2.

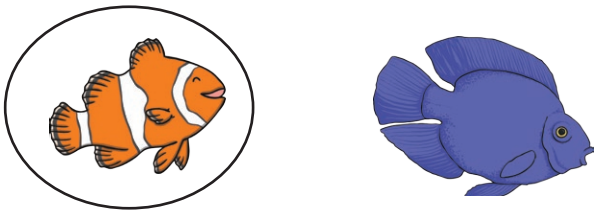

Circle the fish you have the most chance of catching and explain why?

Because there are 7 of this fish and that is the most out of the other fish.

3.

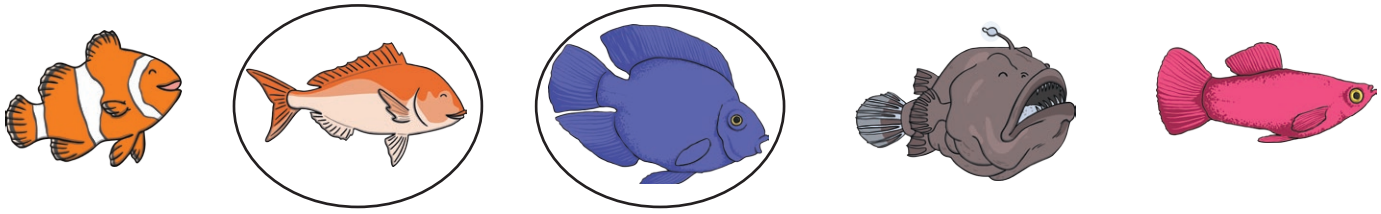

Circle the two fish you have the same chance of catching.

4.

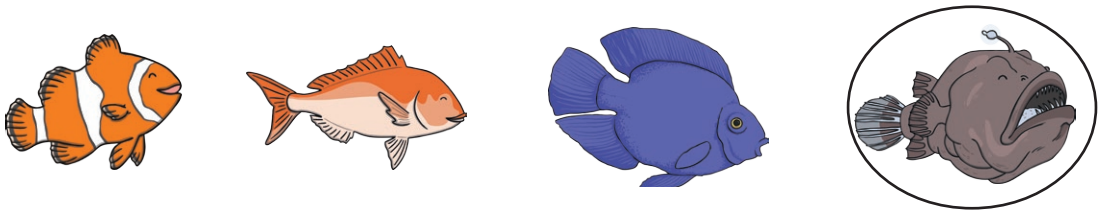

Circle the fish you have the least chance of catching and explain why?

Because there is only 1 of these fish in the bowl and that is the least out of the other fish.

5.

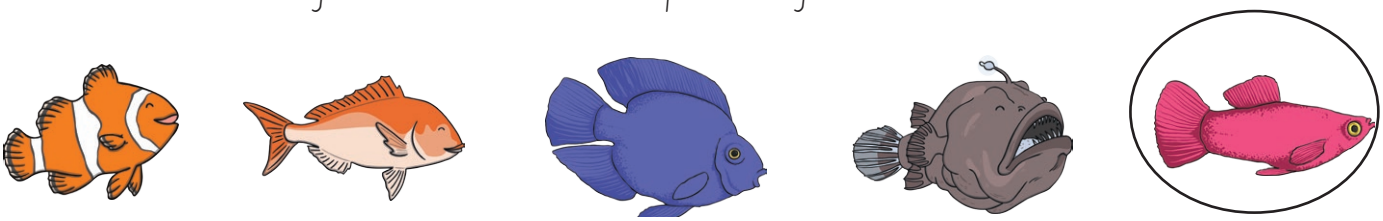

Circle the fish that you won't catch and explain why?

Because there are none of these fish in the bowl.

visit twinkl.com

Chance Fishing – Answers

6.

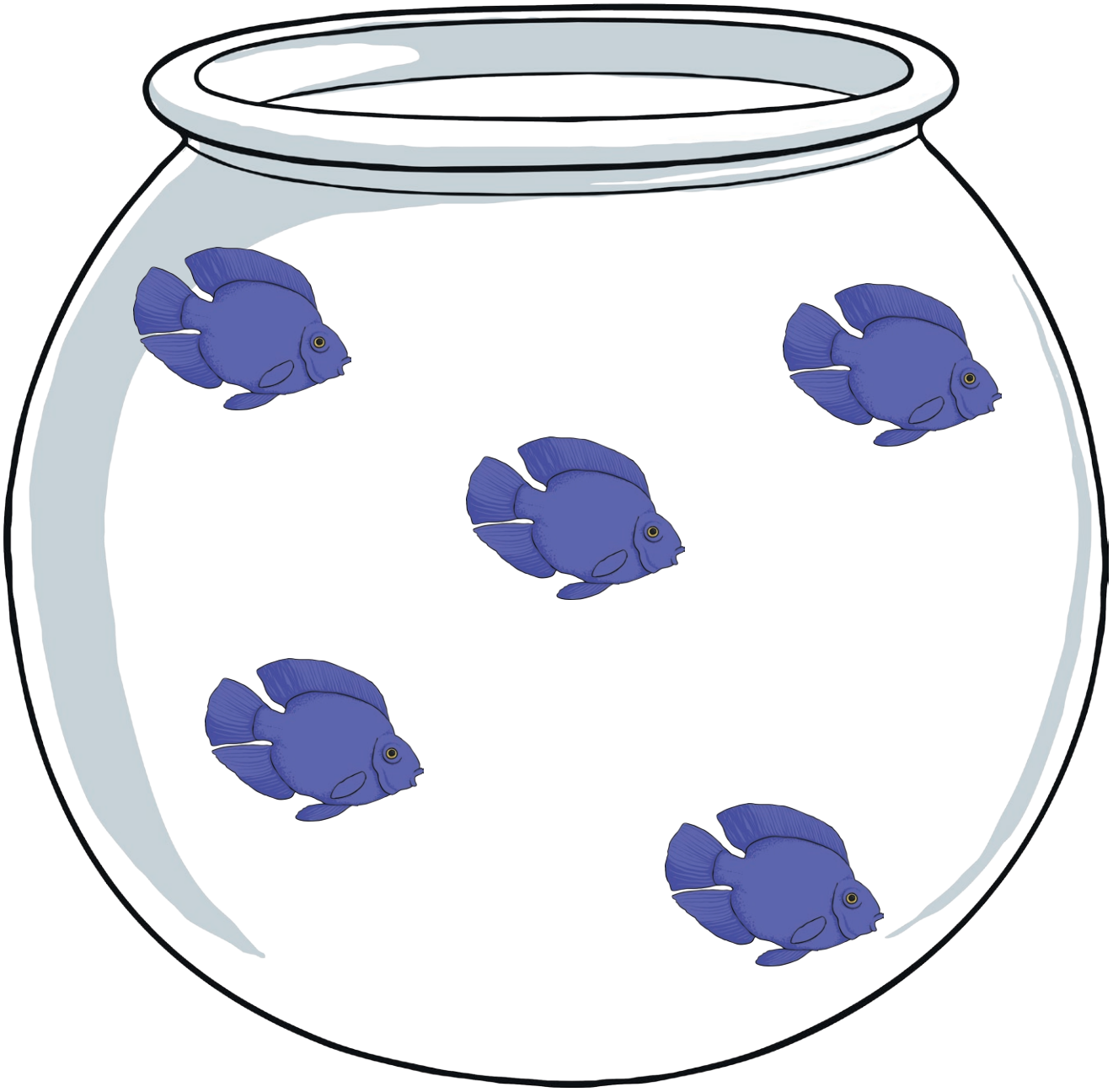

Draw fish in the bowl below to make this sentence true:
   I **will** catch a blue fish.

visit twinkl.com